QT Translations

1.

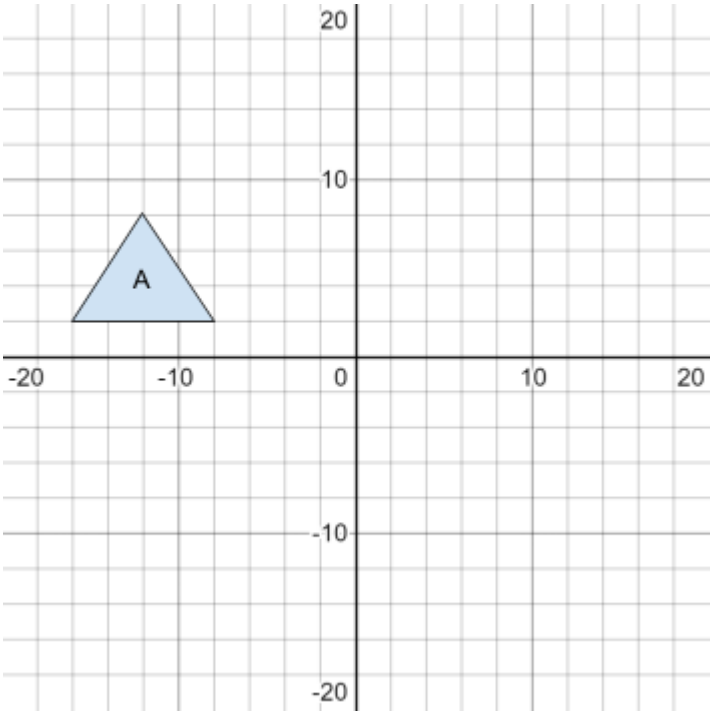

Translate shape A by the vector $\begin{pmatrix} 10 \\ -6 \end{pmatrix}$

2.

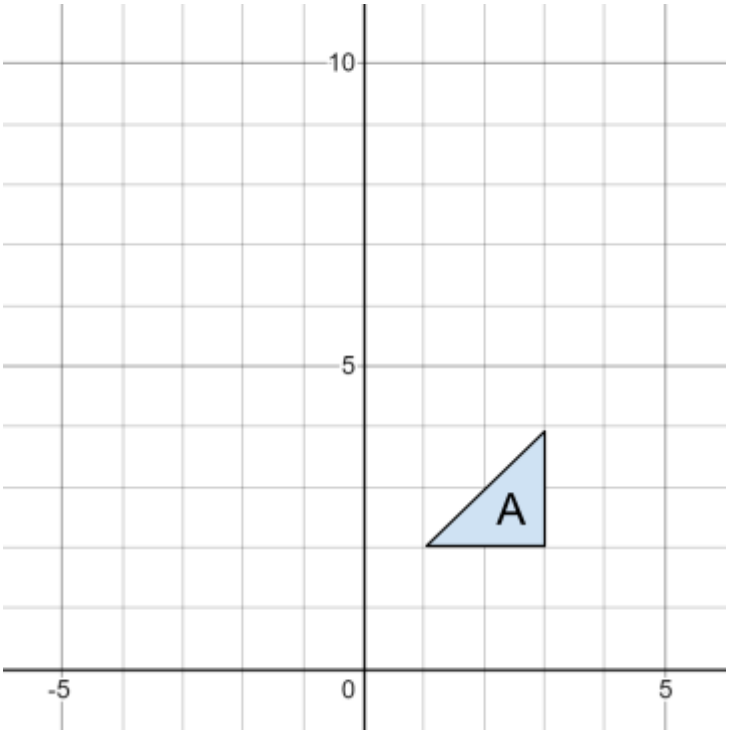

Translate shape A by the vector $\begin{pmatrix} -5 \\ 4 \end{pmatrix}$

3.

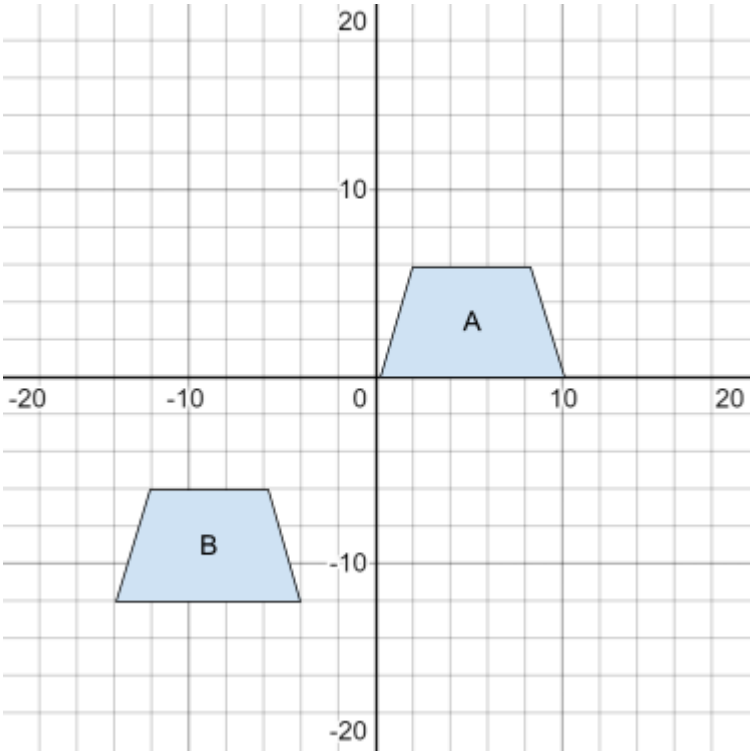

Describe fully the single transformation which maps shape A onto shape B.

4.

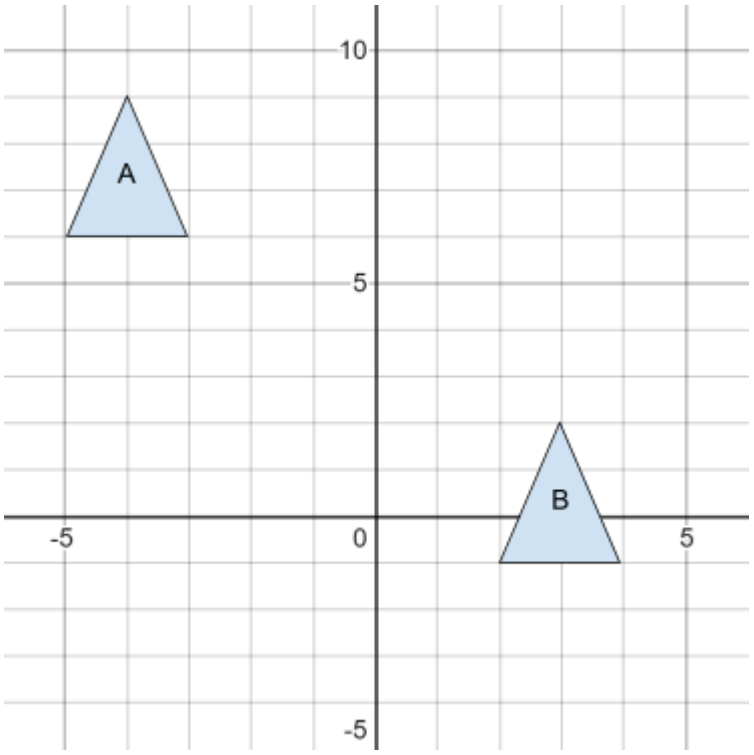

Describe fully the single transformation which maps shape A onto shape B.